Matching coins and notes

Draw lines to match the coins and notes to the correct value.

10p	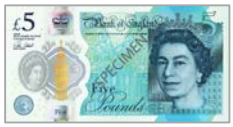
£20	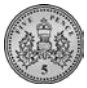
5p	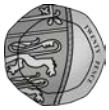
£5	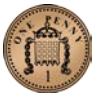
1p	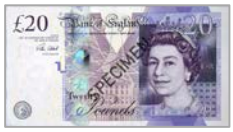
£2	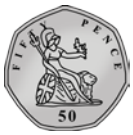
20p	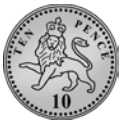
2p	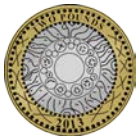
50p	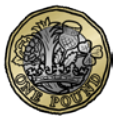
£10	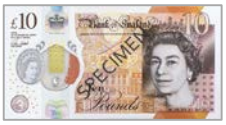
£1	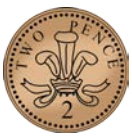

© Primary Stars Education

Answers - Matching coins and notes

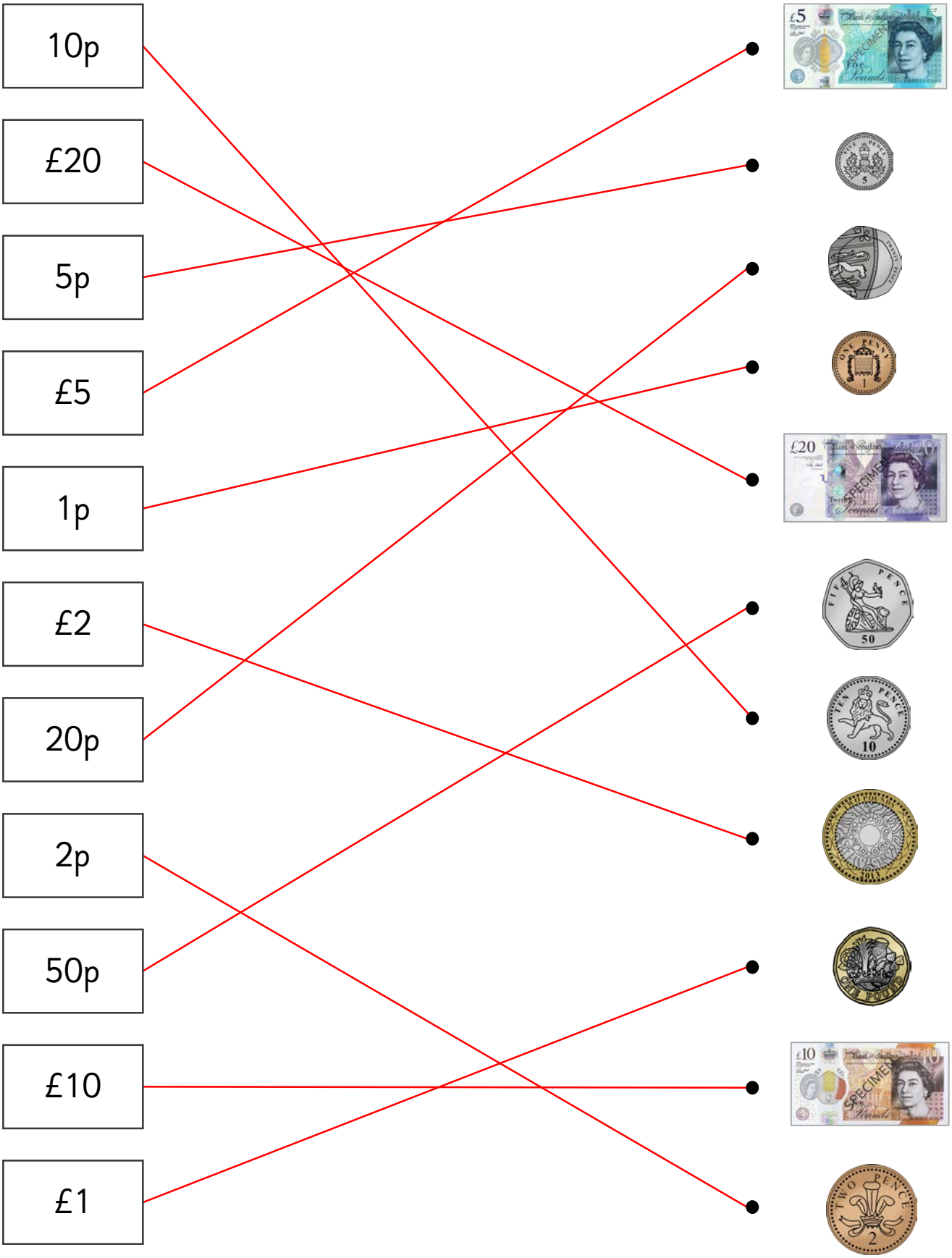

Draw lines to match the coins and notes to the correct value.

© Primary Stars Education