Counting coins

1 Count the coins and write the amount shown.

a 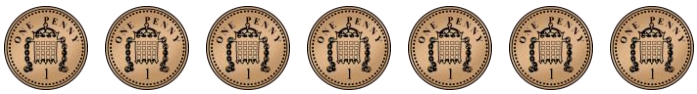 = p

b 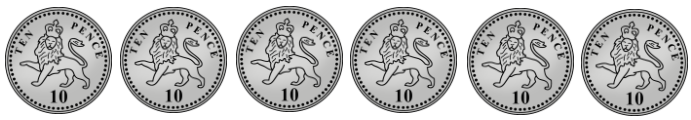 = p

c 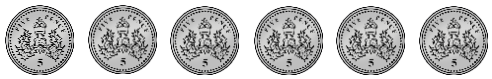 = p

d 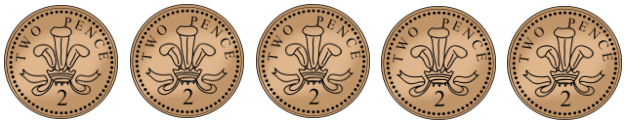 = p

e 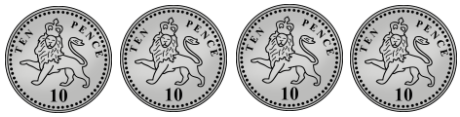 = p

f p = 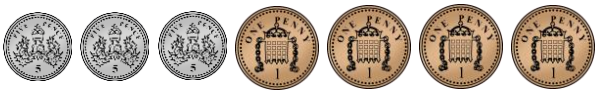

g p = 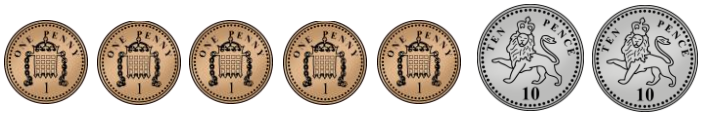

h p = 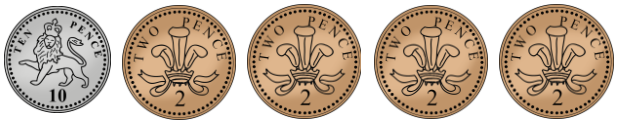

i p = 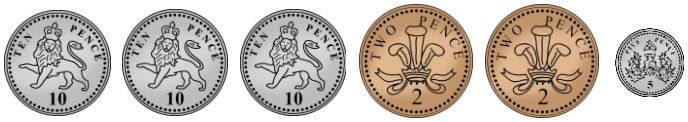

j p = 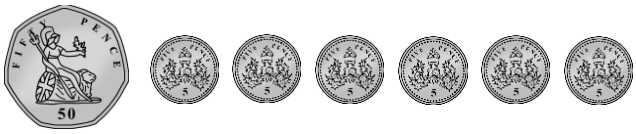

© Primary Stars Education

Counting coins

1 Draw money in each of the piggy banks to show the amounts.

a 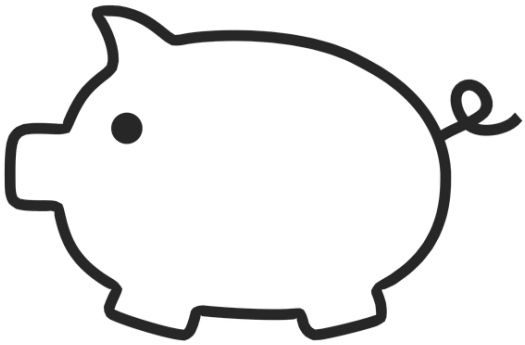	b 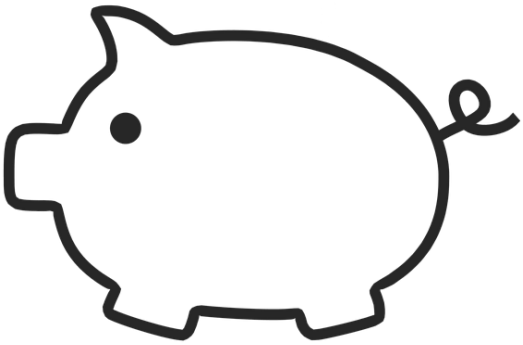
3p	7p
c 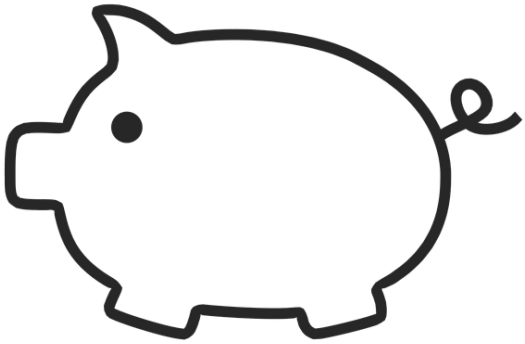	d 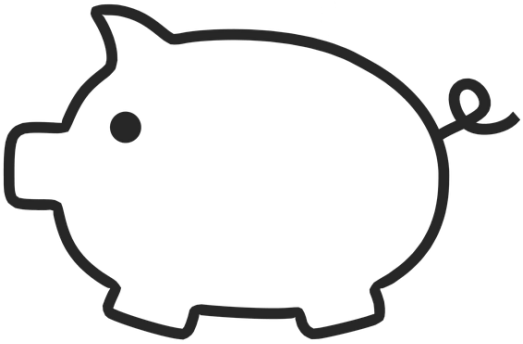
11p	24p
e 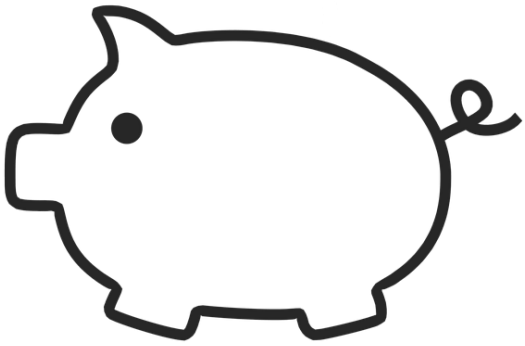	f 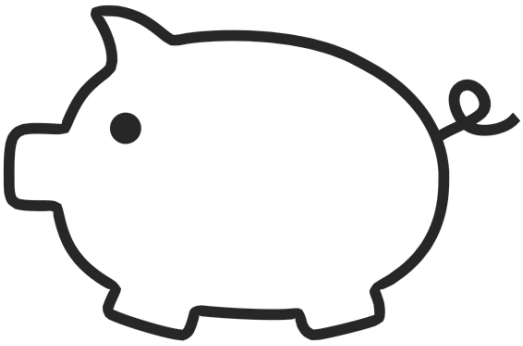
40p	35p
g 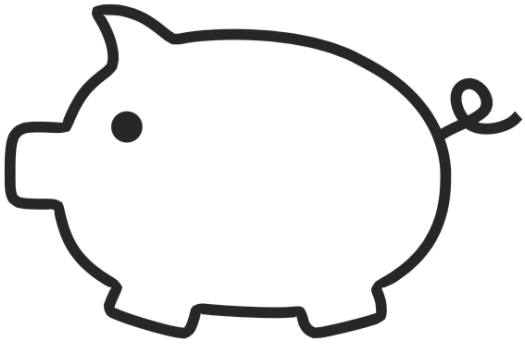	h 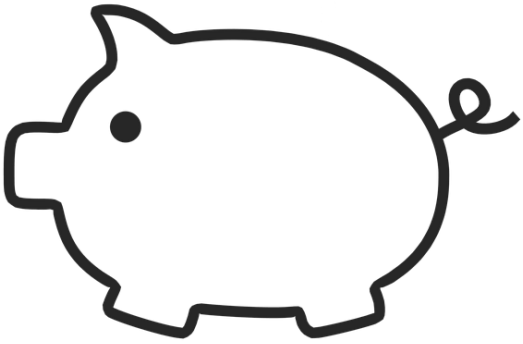
21p	13p

© Primary Stars Education

Counting coins

1 Draw money in each of the piggy banks to show the amounts.

a 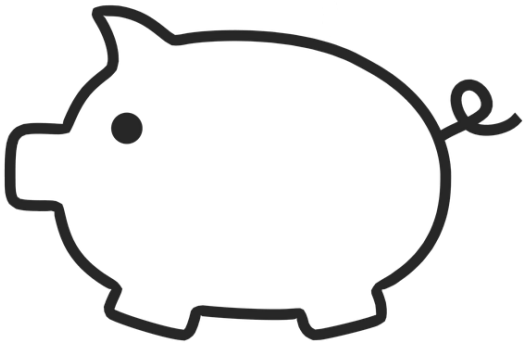	b 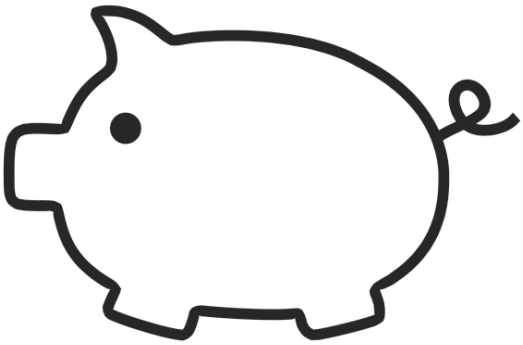
42p	18p
c 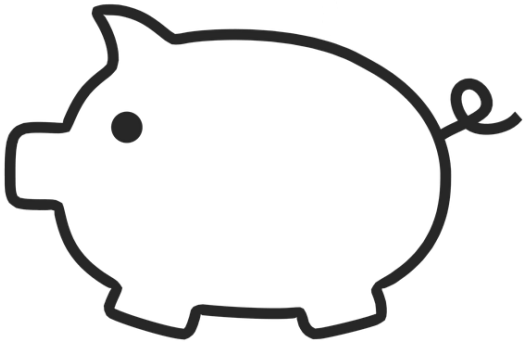	d 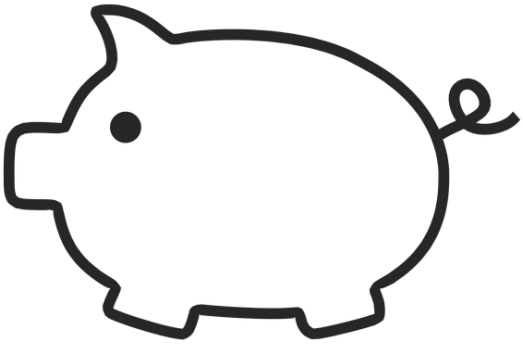
60p	72p
e 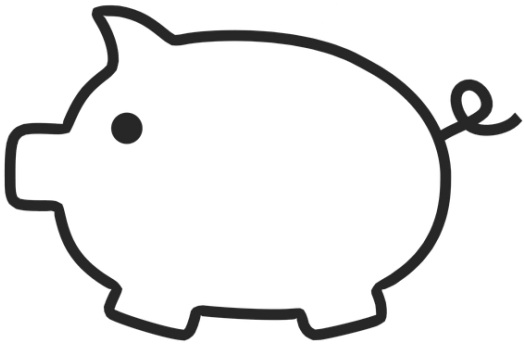	f 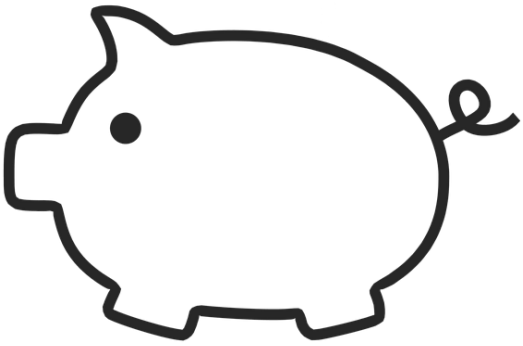
37p	95p
g 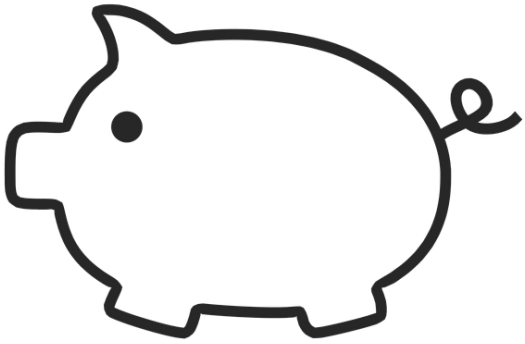	h 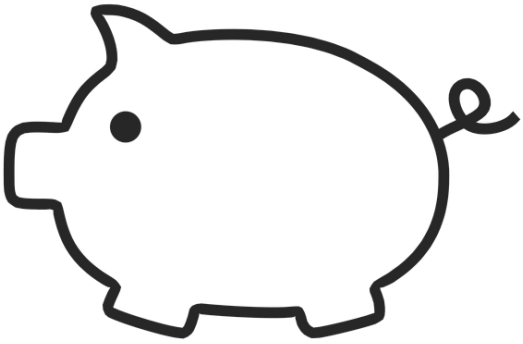
80p	77p

© Primary Stars Education

Counting coins

1 Draw money in each of the piggy banks to show the amounts.

a 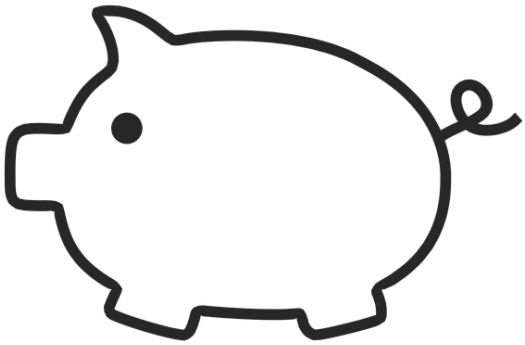	b 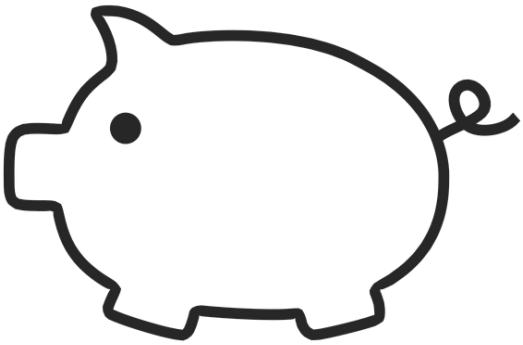
36p	72p
c 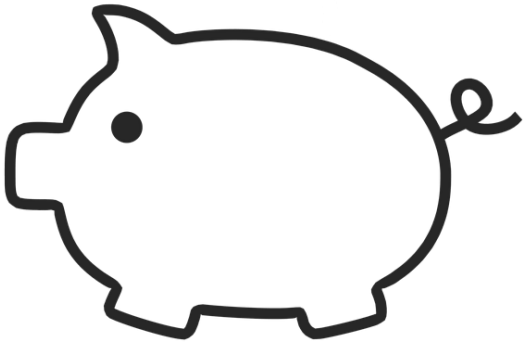	d 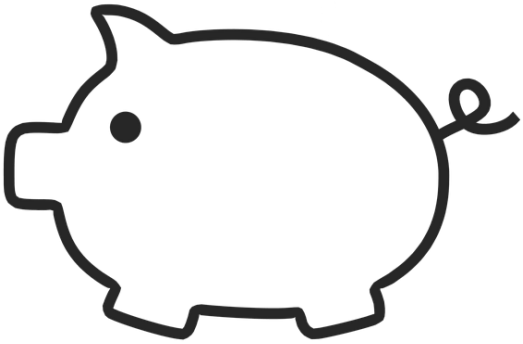
99p	66p
e 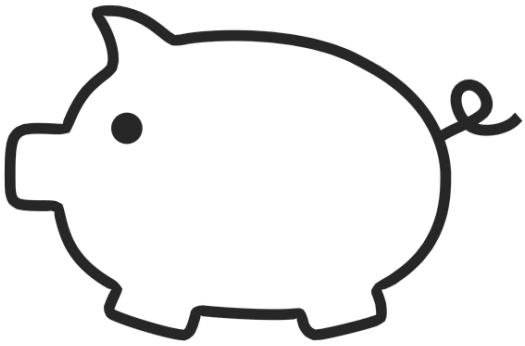	f 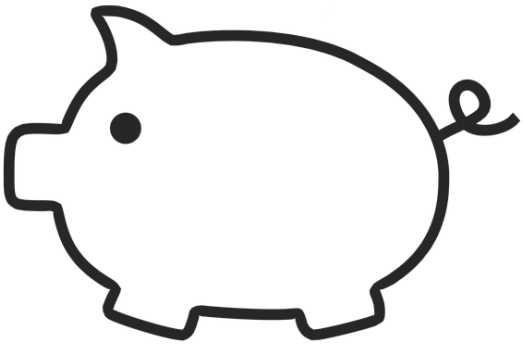
£1 and 5p	£3 and 20p
g 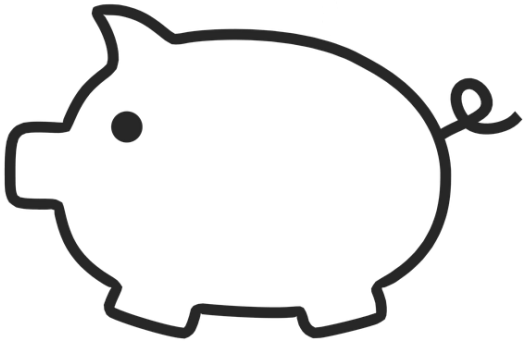	h 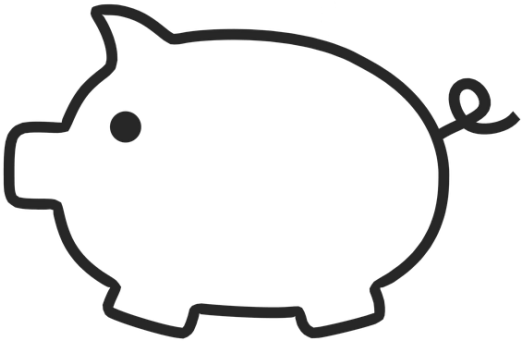
£2 and 40p	£4 and 70p

© Primary Stars Education