Recognise coins

1 Write the correct value underneath each coin.

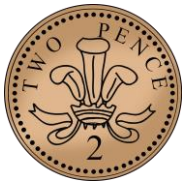	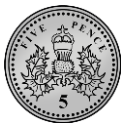	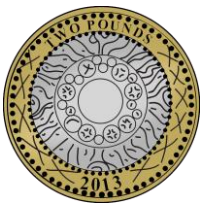	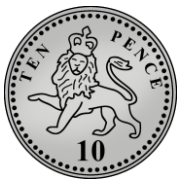
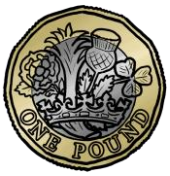	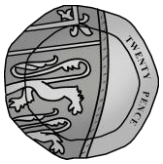	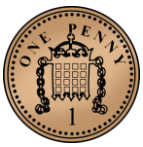	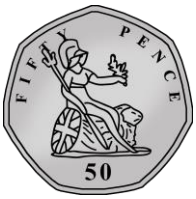

2 Complete the tables below by writing or drawing the correct coins.

a

Pence	Pounds

b

Odd	Even

© Primary Stars Education

Recognise coins

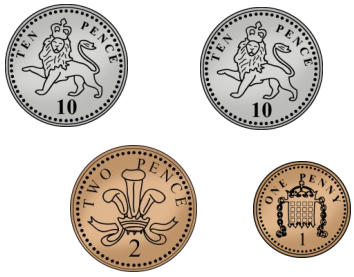

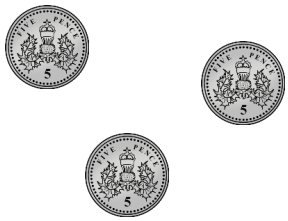

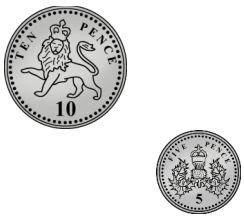

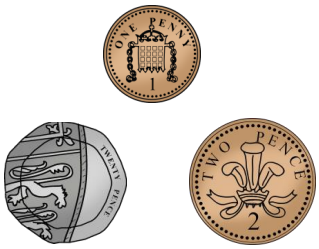

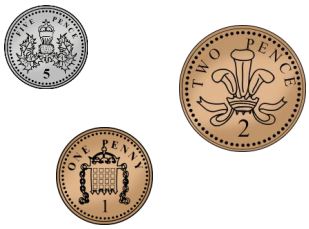

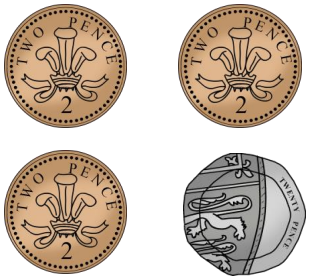

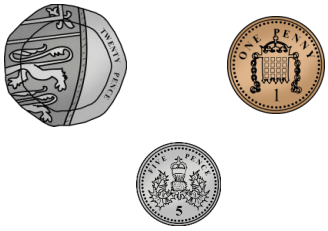

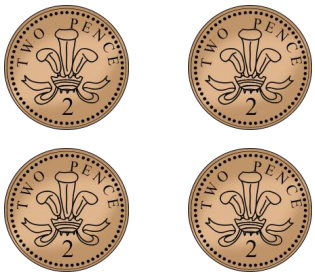

1 Write the amounts shown then match the equal amounts.

© Primary Stars Education

Recognise coins

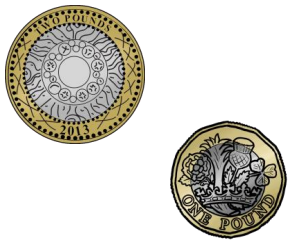

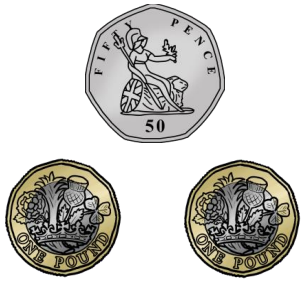

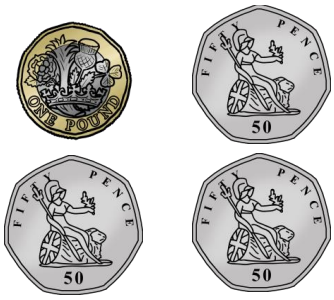

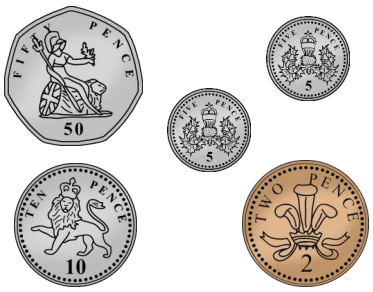

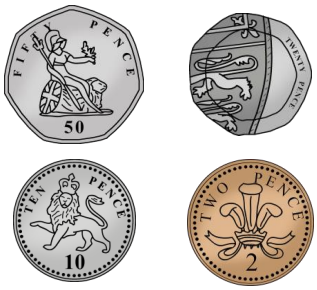

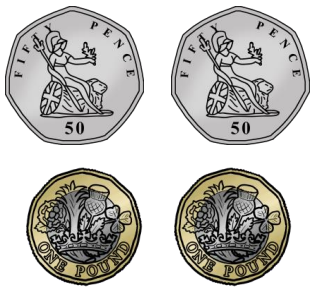

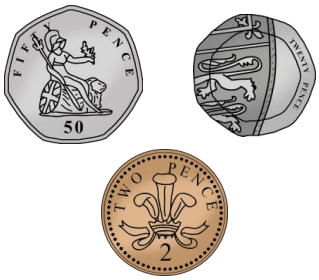

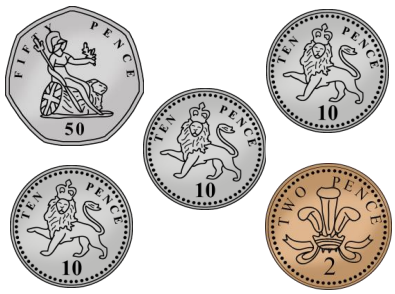

1 Write the amounts shown then match the equal amounts.

© Primary Stars Education

Recognise coins

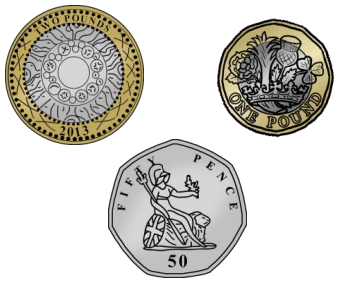

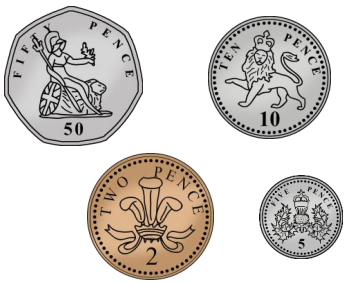

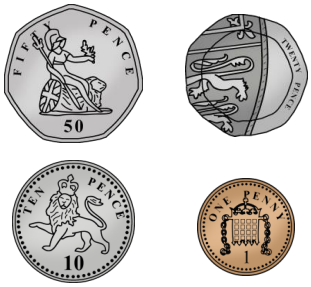

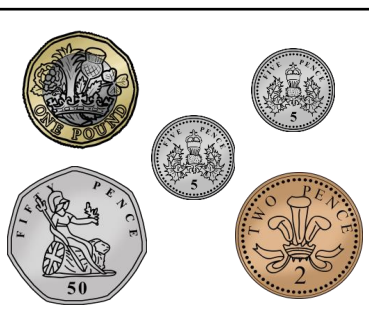

1 Write the amounts then draw coins to show the matched amount in a different way.

© Primary Stars Education