Recognise notes

1 Write the correct value underneath each note.

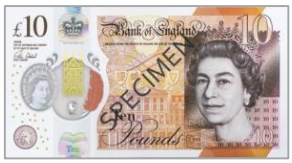	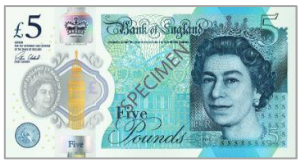	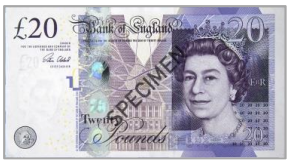

2 Complete the sentences.

a

One	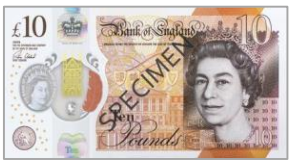	=		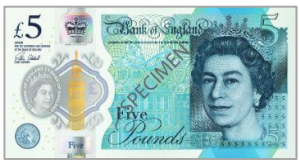

b

	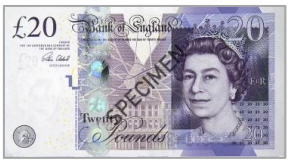	=	Two	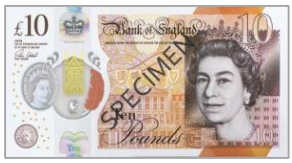

c

	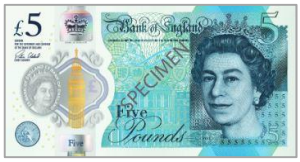	=		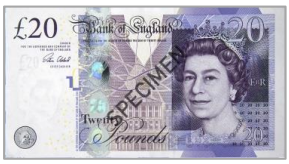

3 Draw the notes that can be used to make the following amounts.

£30	£25	£40

© Primary Stars Education

Recognise notes

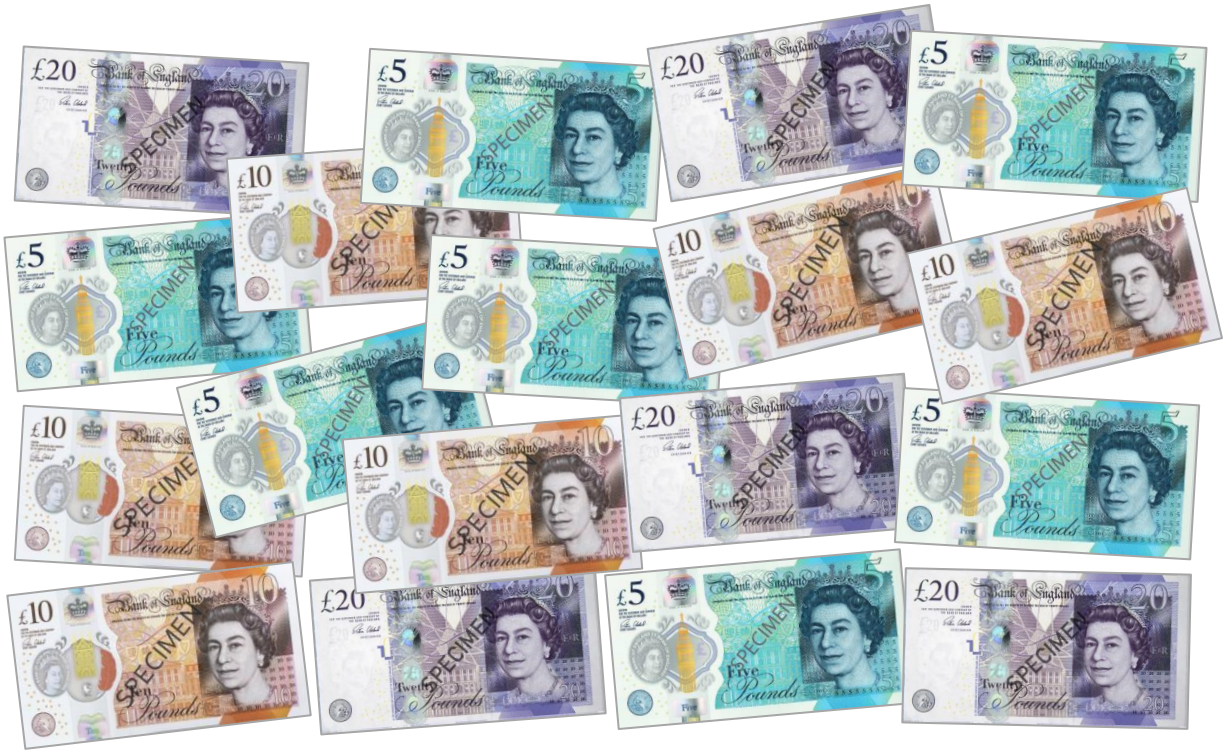

1 Complete the table then complete the sentences.

	What is the value?	How many are there?
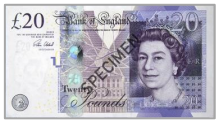		
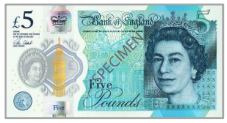		
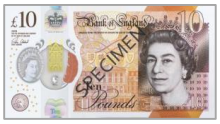		

There are _____ notes altogether.

There are _____ more £5 notes than £20 notes.

There is one fewer £_____ note than £10 notes.

© Primary Stars Education

Counting notes

Colour the coins and notes to show the amounts shown.

£10	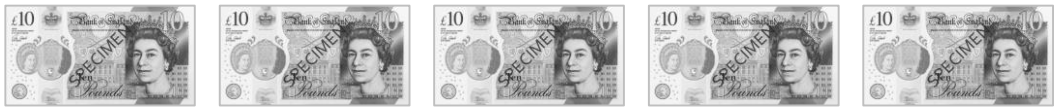
£30	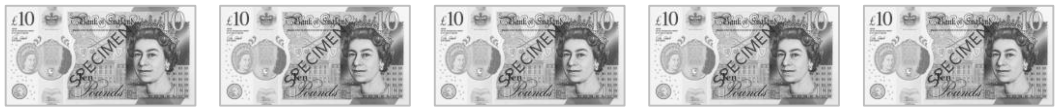
£15	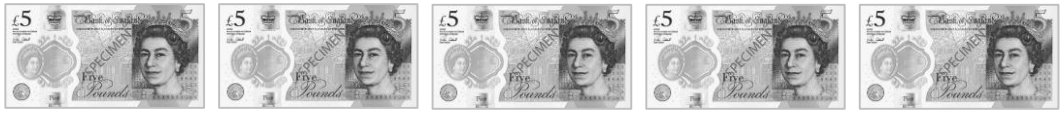
£25	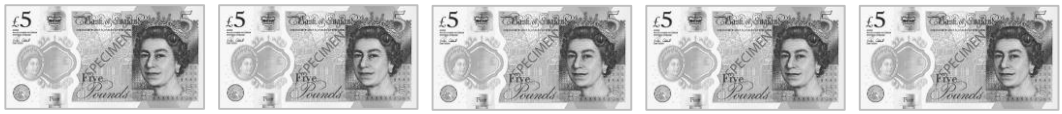
£40	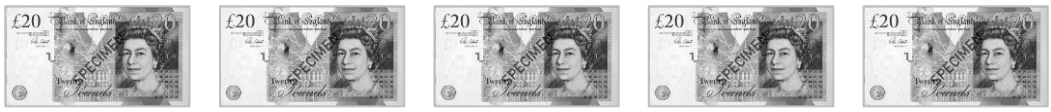
£20	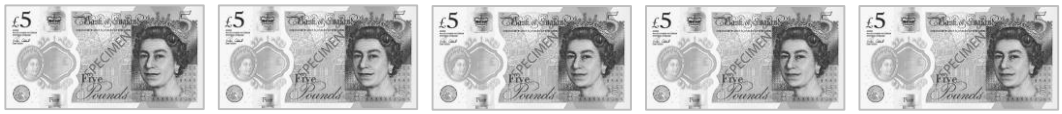
£25	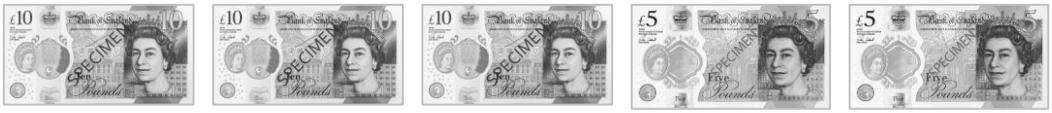
£30	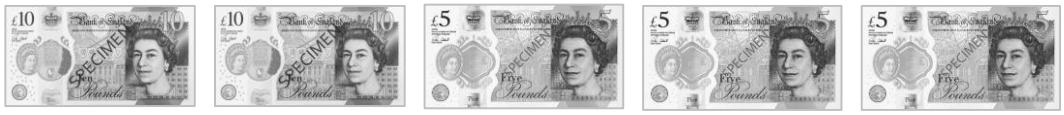

© Primary Stars Education